NAME _____ DATE _____

SIMPLE FRACTIONS

What fraction does the shape show?

1.

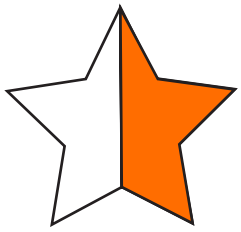

What fraction of the simple is orange?

☐ $\frac{1}{2}$ ☐ $\frac{1}{3}$ ☐ $\frac{1}{4}$ ☐ $\frac{1}{5}$

2.

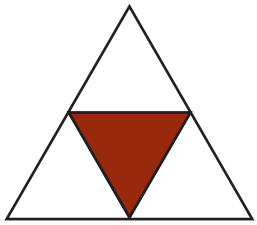

What fraction of the shape is brown?

☐ $\frac{1}{2}$ ☐ $\frac{1}{3}$ ☐ $\frac{1}{4}$ ☐ $\frac{1}{5}$

3.

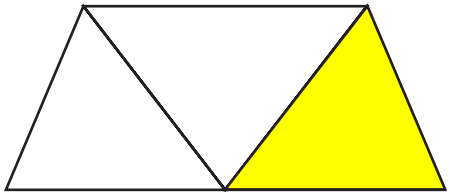

What fraction of the shape is yellow?

☐ $\frac{1}{2}$ ☐ $\frac{1}{3}$ ☐ $\frac{1}{4}$ ☐ $\frac{1}{5}$

4.

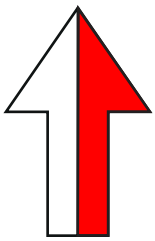

What fraction of the shape is red?

☐ $\frac{1}{2}$ ☐ $\frac{1}{3}$ ☐ $\frac{1}{4}$ ☐ $\frac{1}{5}$

edubuzzkids.com © 2013. All Rights Reserved.